Think together

1

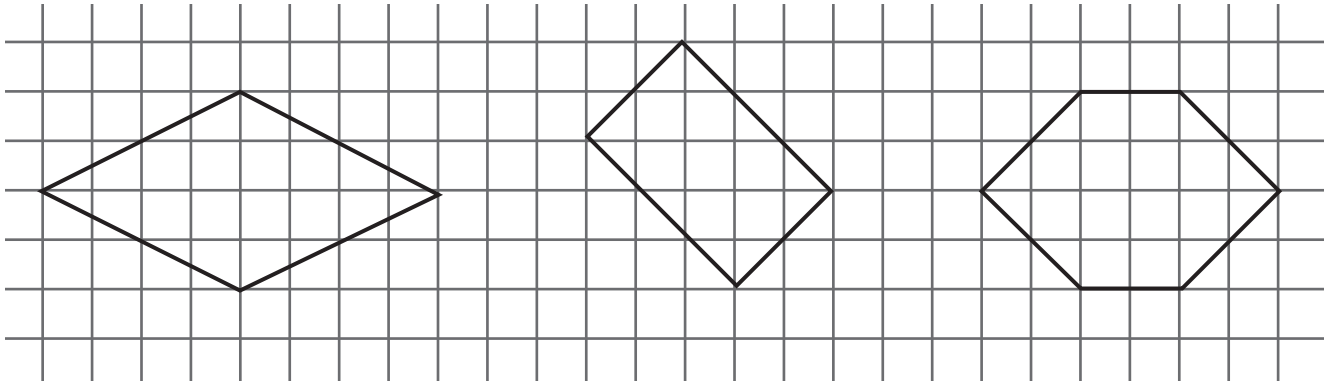

Explain why each shape is irregular.

The rhombus is irregular because the _____ are not all the same size.

The rectangle is irregular because _____ .

The hexagon is _____ .

2

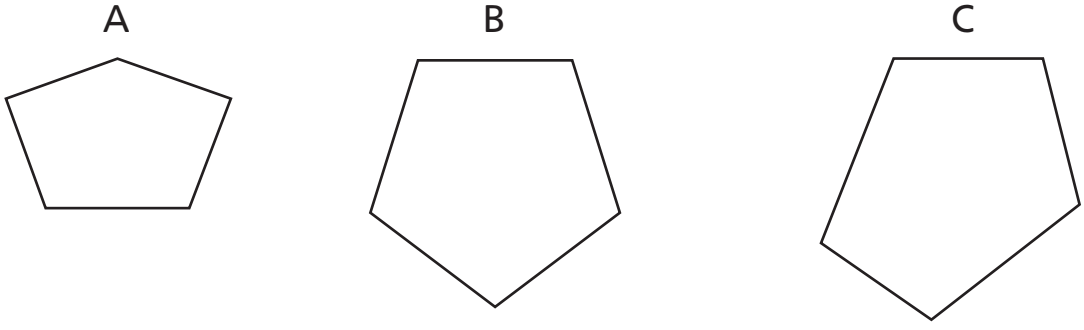

Measure the angles and the sides of the pentagons. Which one is regular? How do you know?

_____ is regular because _____ .

CHALLENGE

3 Max and Ambika are making shapes on different geoboards.

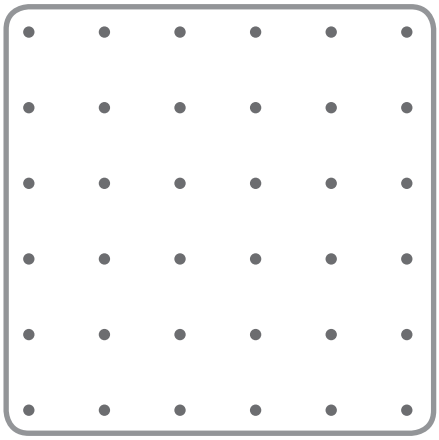

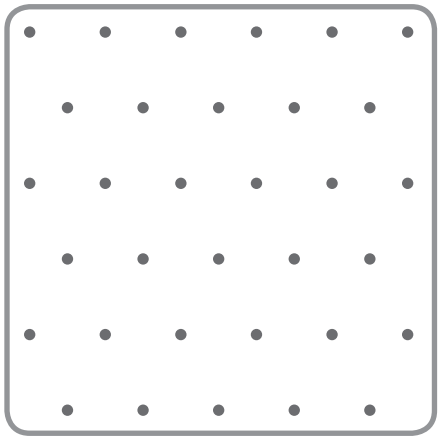

I will make a regular quadrilateral.

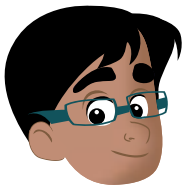

Max

I will make a regular hexagon.

Ambika

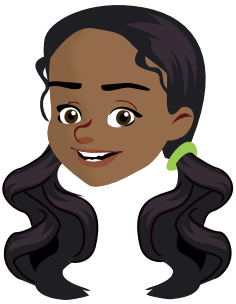

a) Which geoboard should each child use?

b) Which regular shapes could Max and Ambika make on the different boards?

c) Which regular shapes cannot be made on either board?

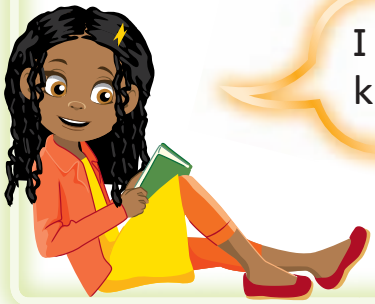

I will make a list of all the regular shapes I know and try to make them on a geoboard.

→ Practice book 5C p87