Count sides on 2D shapes

1 Complete the sentences to describe the shapes.

a)

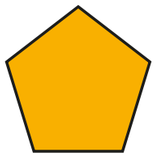

A pentagon has ☐ sides.

b)

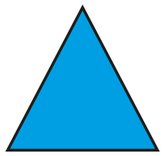

A triangle has ☐ sides.

c)

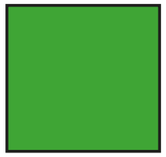

A _____ has ☐ sides.

d)

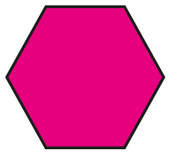

A _____ has ☐ sides.

2

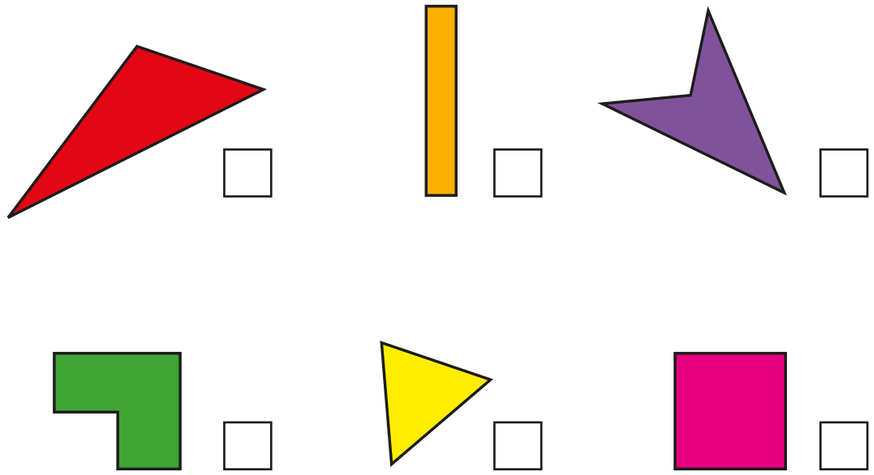

Tick the 4-sided shapes.

Did your partner tick the same shapes?

3

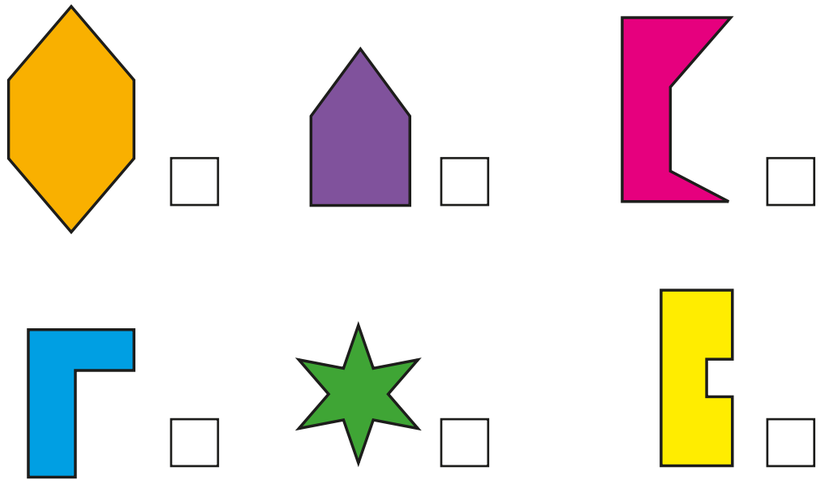

Tick the 6-sided shapes.

Compare answers with a partner.

© White Rose Maths 2019

4 Complete the table.

Name	Shape	Number of sides
	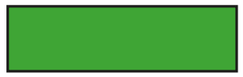	
		3
pentagon		
		6
square		
		8
	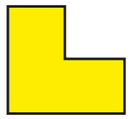	

5

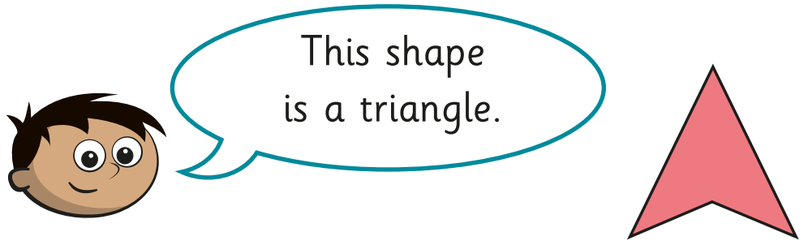

Is Amir correct? _____

How do you know?

6

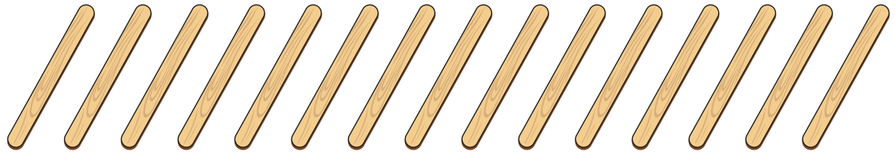

Use 15 lolly sticks to make three shapes.

Draw your shapes.

Did your partner make the same shapes?

What happens if you use more or fewer lolly sticks?

© White Rose Maths 2019