Name Date

TELLING THE TIME TO 5 MINUTES SHEET 1A

Draw lines to match the correct digital time to each clock.

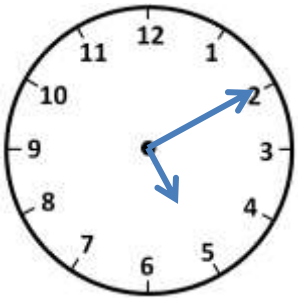

20 to 8

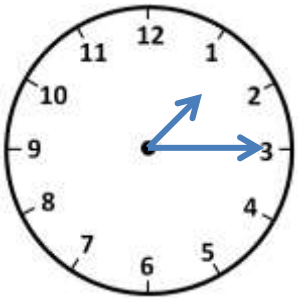

Quarter past 1

5 past 6

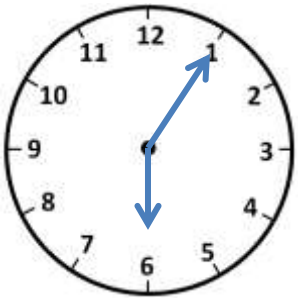

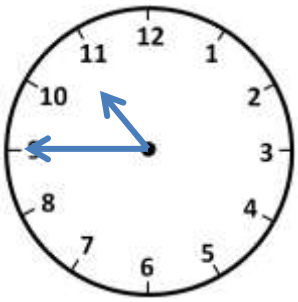

10 past 5

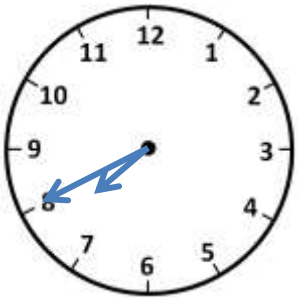

20 past 8

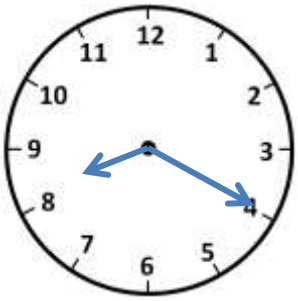

Quarter to 11

Free Math Sheets, Math Games and Math Help
MATH-SALAMANDERS.COM

Name Date

TELLING THE TIME TO 5 MINUTES SHEET 1A ANSWERS

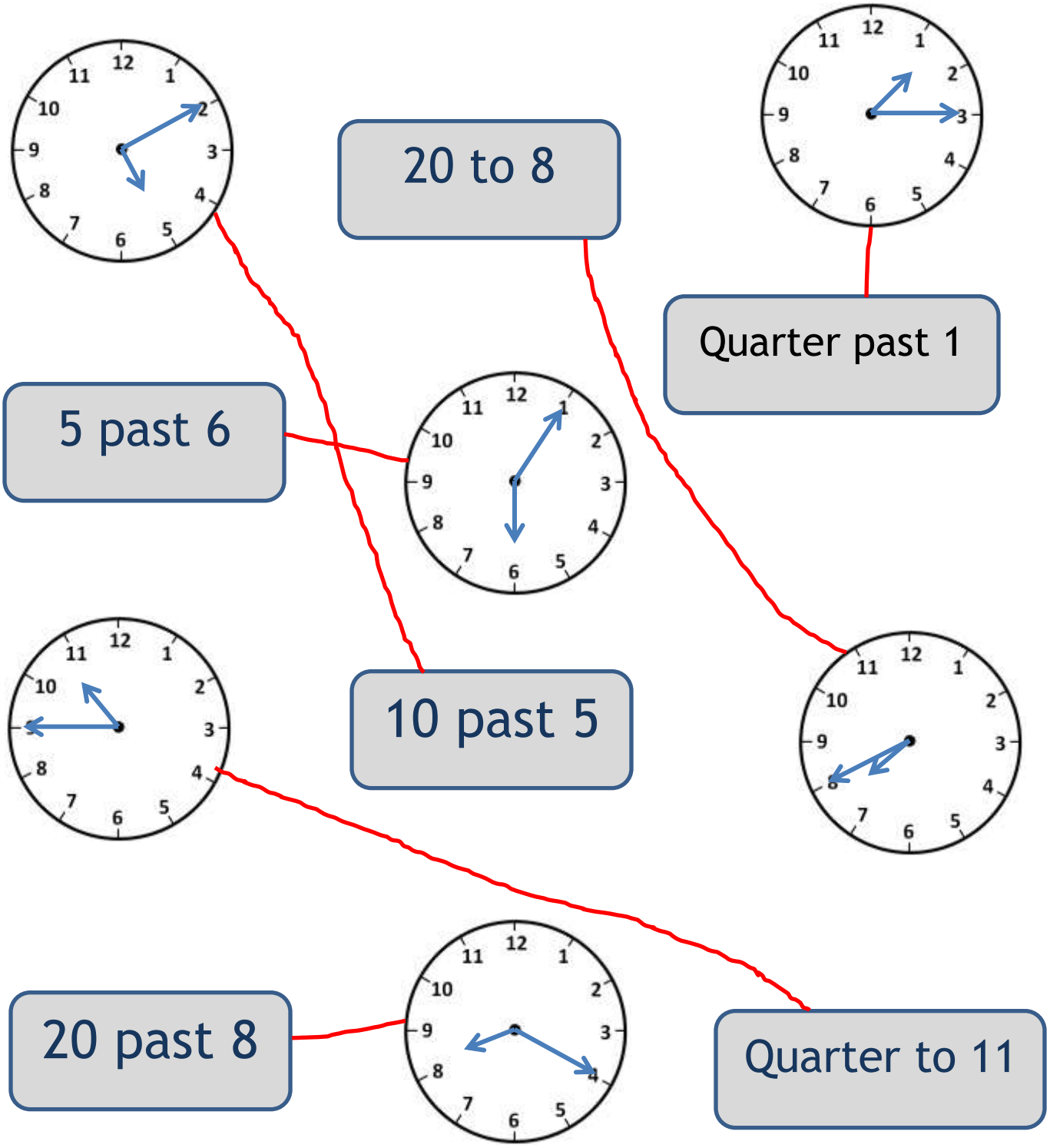

Free Math Sheets, Math Games and Math Help
MATH-SALAMANDERS.COM