L.O. : I can find the area of compound shapes. Date: _____

Fluency:

1)

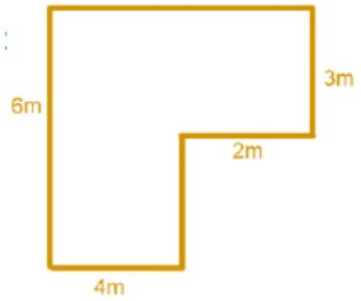

Find the area of the compound shape.

How many ways can we split the compound shape?

Is there more than one way?

2) Find the area of the following shapes. Calculate in your book.

a)

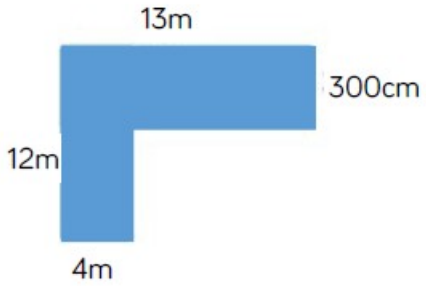

b)

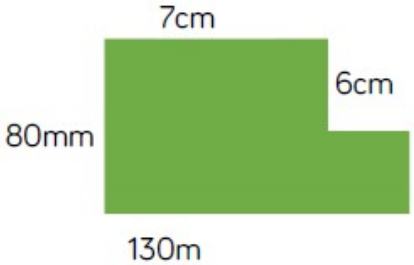

3) Find the area of the following shapes. Calculate in your book.

a)

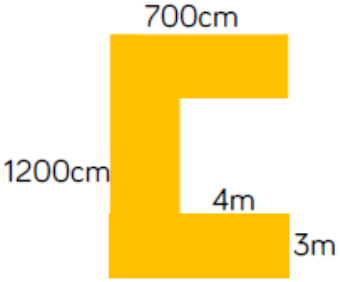

b)

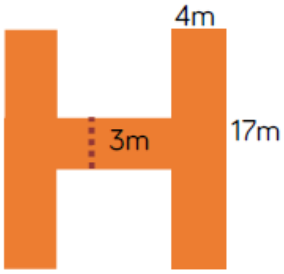

Reasoning

4)

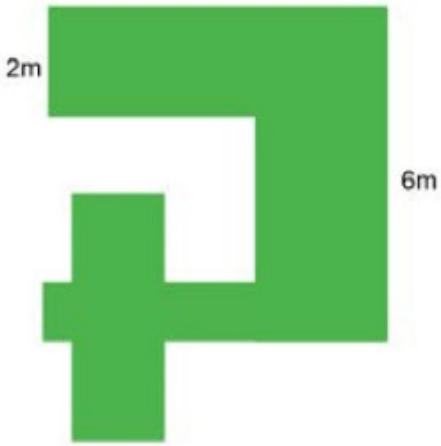

Investigate how many different ways you can split the following shape to find its area. Add plausible/sensible measurements and find the area.

Diving Deeper:

5)

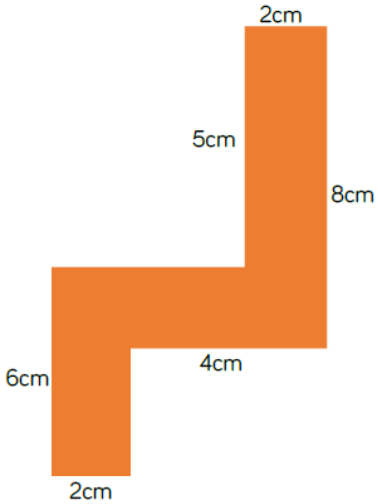

Jack has a shape with an area of 36 cm^2. Find 3 different possible compound shapes with the same area.

Please mark yourself on the learning line. How do you feel about the learning in this lesson?