L.O.: I can reactivate my prior knowledge.

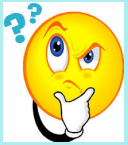

Think & discuss with a parent

Mr Robinson wants to re-turf his garden (lay a new lawn), which has the shape of a rectangle and measures nine metres by eight metres. The shop assistant quotes him £136 for the whole garden, as turf costs £4 per m^2.

Is the quote correct or incorrect? Explain.

L.O.: I can find area of compound shapes.

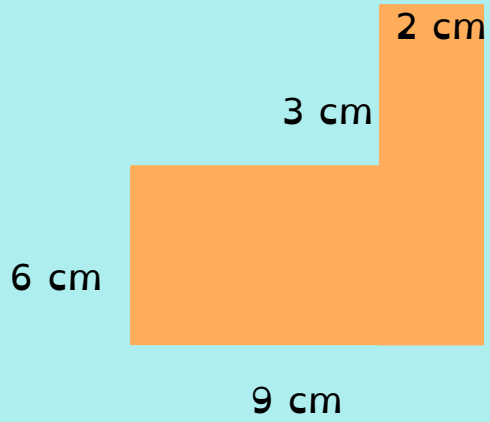

Think & Discuss with somebody else: What is the area of this shape? How could I find the area of this shape?

Sentence-Stems:

- To find area of this compound shape, I first need to ...,
  ... then I ...
  ... and finally, I need to ...

Keywords:

square, multiply, product, measure, millimetre, centimetre, metre, kilometre, length, width, depth, perimeter, area, volume, ruler, measuring tape, metre stick ...

L.O.: I can find area of compound shapes.

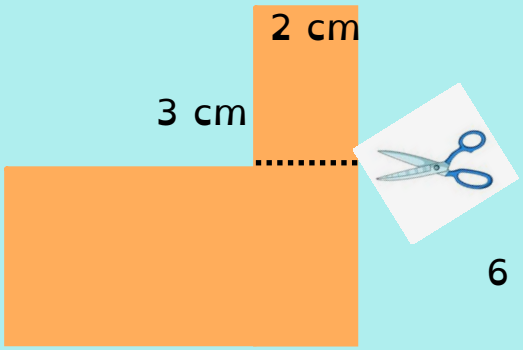

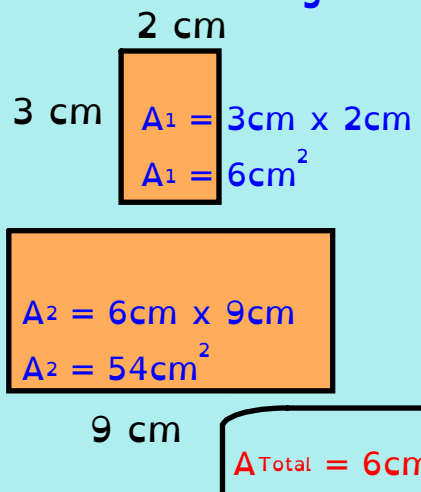

You are right, I have to split the shape into rectangles.

Then I calculate the individual areas and add them together.

$A_1 = 3cm \times 2cm$

$A_1 = 6cm^2$

$A_2 = 6cm \times 9cm$

$A_2 = 54cm^2$

$A_{Total} = 6cm^2 + 54cm^2$

$A_{Total} = 60cm^2$

Sentence-Stems:

- To find area of this compound shape, I first need to ...,
  ... then I ...
  ... and finally, I need to ...

Keywords:

square, multiply, product, measure, millimetre, centimetre, metre, kilometre, length, width, depth, perimeter, area, volume, ruler, measuring tape, metre stick ...

L.O.: I can find area of compound shapes.

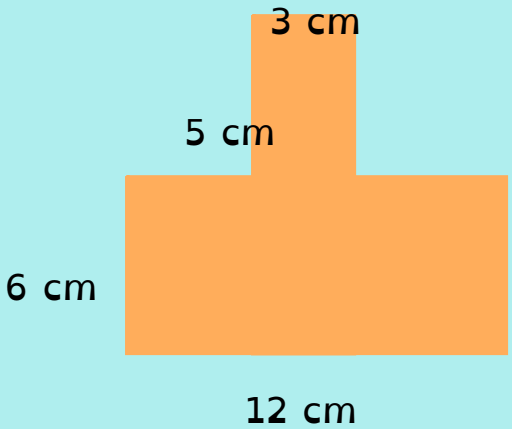

Your turn: What is the area of this shape?

Sentence-Stems:

- To find area of this compound shape, I first need to ...,
  ... then I ...
  ... and finally, I need to ...

Keywords:

square, multiply, product, measure, millimetre, centimetre, metre, kilometre, length, width, depth, perimeter, area, volume, ruler, measuring tape, metre stick ...

L.O.: I can find area of compound shapes.

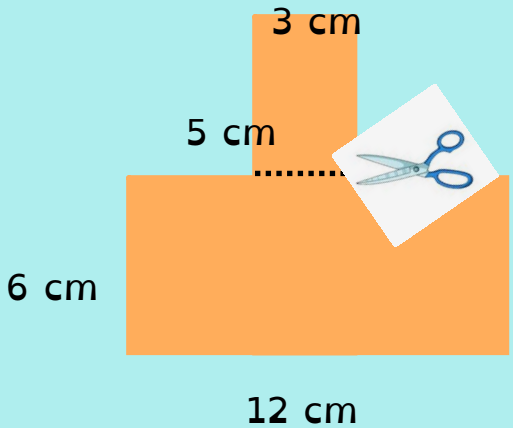

Your are right, the area is

3 cm

5 cm

$A_1 = 5cm \times 3cm$

$A_1 = 15cm^2$

6 cm

$A_2 = 6cm \times 12cm$

$A_2 = 72cm^2$

12 cm

$A_{Total} = 15cm^2 + 72cm^2$

$A_{Total} = 87cm^2$

Sentence-Stems:

- To find area of this compound shape, I first need to ...,
  ... then I ...
  ... and finally, I need to ...

Keywords:

square, multiply, product, measure, millimetre, centimetre, metre, kilometre, length, width, depth, perimeter, area, volume, ruler, measuring tape, metre stick ...

L.O.: I can find area of compound shapes.

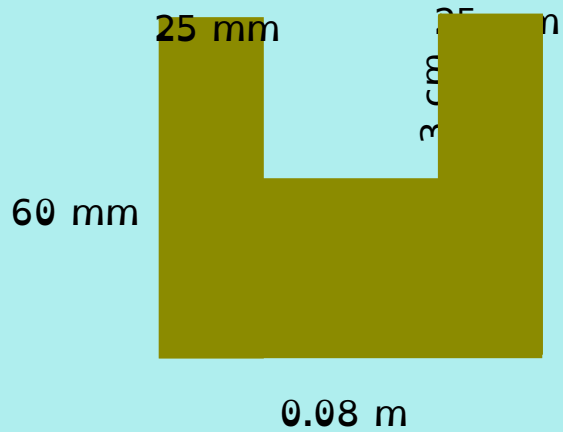

What makes finding the area of this shape tricky?

How can we find the area?

Sentence-Stems:

- To find area of this compound shape, I first need to ...,
  ... then I ...
  ... and finally, I need to ...

Keywords:

square, multiply, product, measure, millimetre, centimetre, metre, kilometre, length, width, depth, perimeter, area, volume, ruler, measuring tape, metre stick ...

L.O.: I can find area of compound shapes.

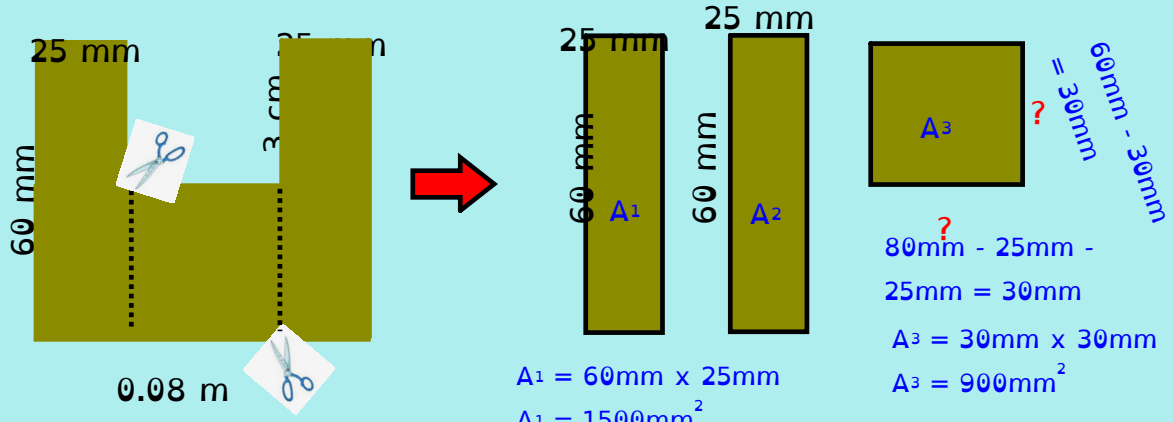

Correct! The shape needs to be split into 3 parts, some measurements are missing and there are different measurements.

80mm - 25mm - 25mm = 30mm

A_3 = 30mm x 30mm

A_3 = 900mm^2

A_1 = 60mm x 25mm

A_1 = 1500mm^2

A_2 = 60mm x 25mm

A_2 = 1500mm^2

A_{Total} = 1500mm^2 + 1500mm^2 +900mm^2

A_{Total} = 3900mm^2

Sentence-Stems:

- To find area of this compound shape, I first need to ...,
  ... then I ...
  ... and finally, I need to ...

Keywords:

square, multiply, product, measure, millimetre, centimetre, metre, kilometre, length, width, depth, perimeter, area, volume, ruler, measuring tape, metre stick ...

L.O.: I can find area of compound shapes.

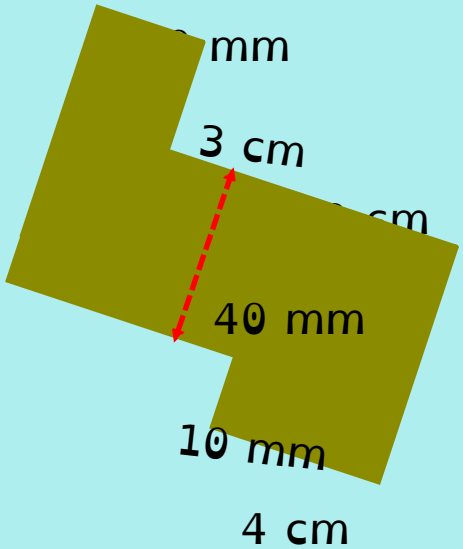

Partner-Task: True or false? Explain.

The area of this compound shapes is 57 cm^2.

Sentence-Stems:

- To find area of this compound shape, I first need to ...,
  ... then I ...
  ... and finally, I need to ...

Keywords:

square, multiply, product, measure, millimetre, centimetre, metre, kilometre, length, width, depth, perimeter, area, volume, ruler, measuring tape, metre stick ...

L.O.: I can find area of compound shapes.

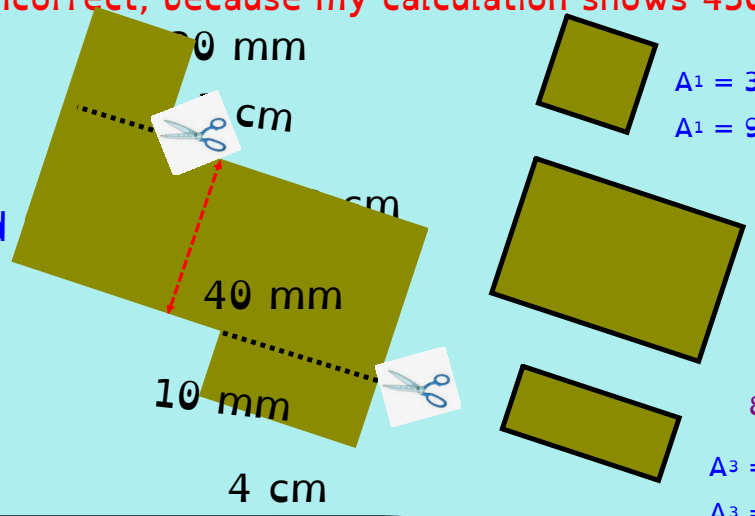

~~Check! The answer stating that the area of the compound shape is $57cm^2$ is incorrect, because my calculation shows $4500mm^2$ /$45cm^2$.~~

The area of this compound shapes is $57\ cm^2$.

$A_1 = 30mm \times 30mm$

$A_1 = 900mm^2$

$3cm \times 3cm = 9cm^2$

$A_2 = 80mm \times 40mm$

$A_2 = 3200mm^2$

$8cm \times 4cm = 32cm^2$

$A_3 = 10mm \times 40mm$

$A_3 = 400mm^2$

$1cm \times 4cm = 4cm^2$

$A_{Total} = 900mm^2 + 3200mm^2 + 400mm^2$

$A_{Total} = 4500mm^2$

$9cm^2 + 32cm^2 + 4cm = 45cm^2$

Sentence-Stems:

- To find area of this compound shape, I first need to ...,
  ... then I ...
  ... and finally, I need to ...

Keywords:

square, multiply, product, measure, millimetre, centimetre, metre, kilometre, length, width, depth, perimeter, area, volume, ruler, measuring tape, metre stick ...

L.O.: I can find area of compound shapes.

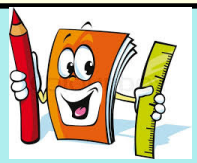

Task: Complete the tasks from your sheet.

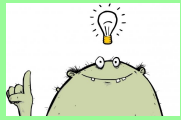

Plenary

RL: Explain in your own words and about 3 sentences, how to find the area of compound shapes.

Sentence-Stems:

- To find area of this compound shape, I first need to ...,
  ... then I ...
  ... and finally, I need to ...

Keywords:

square, multiply, product, measure, millimetre, centimetre, metre, kilometre, length, width, depth, perimeter, area, volume, ruler, measuring tape, metre stick ...

L.O.: I can find area of compound shapes.

BONUS QUESTION

The area of this compound shapes is 83 cm^2.

Partner-Task: True or false? Explain.

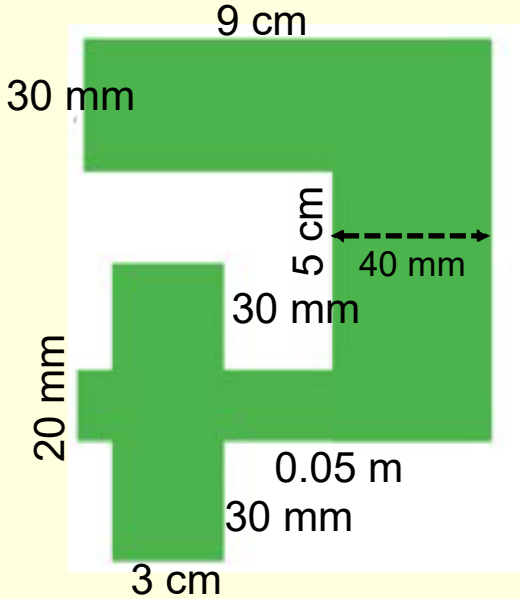

Sentence-Stems:

- I agree/disagree, because ...
- To find area of this compound shape, I first need to ...,
  ... then I ...
  ... and finally, I need to ...

Keywords:

square, multiply, product, measure, millimetre, centimetre, metre, kilometre, length, width, depth, perimeter, area, volume, ruler, measuring tape, metre stick ...